たりないぶんを足してみよう　がつ　にち　なまえ

1　●の かずが ぜんぶで 10になるように●をかきましょう。

①
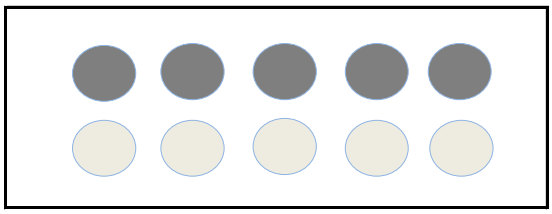

②
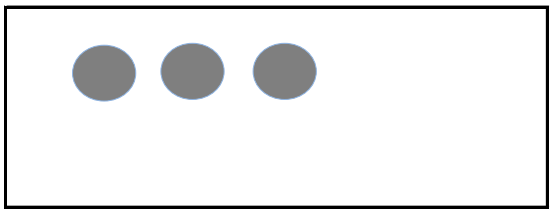

③
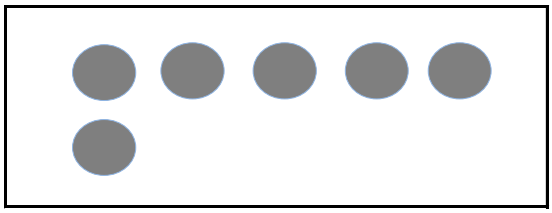

④
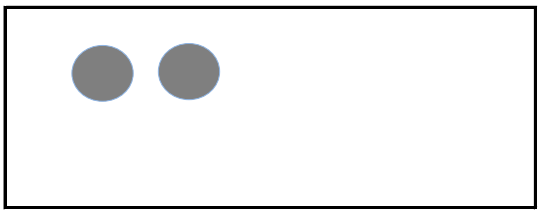

⑤
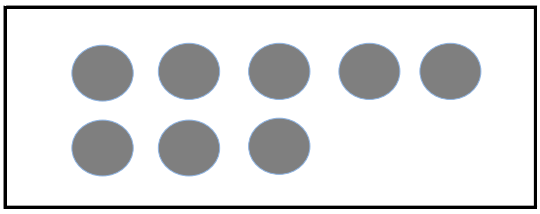

⑥
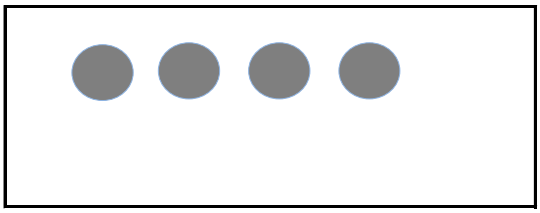

2　ひだりとみぎの ●のかずが ぜんぶで10になるように みぎの□に●をかきましょう。

①
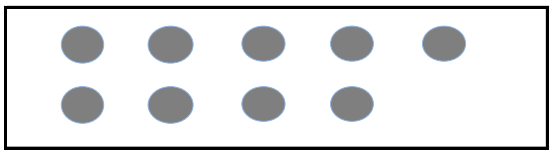
と
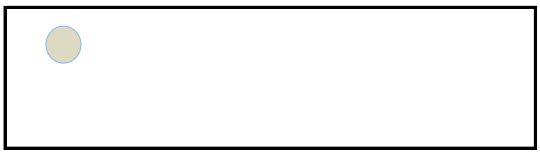

②
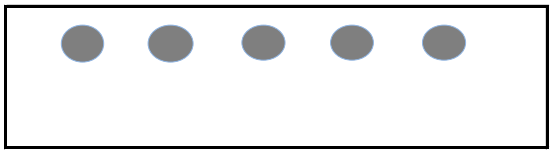
と
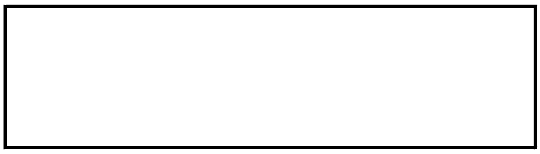

③
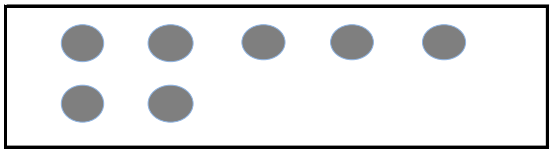
と
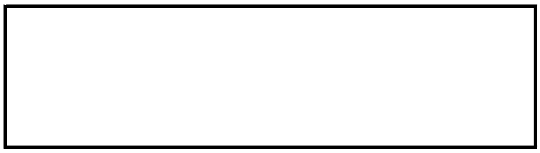

④
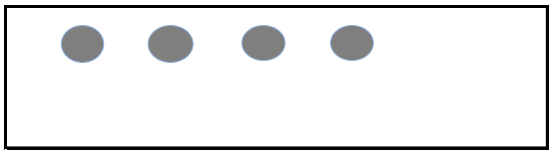
と
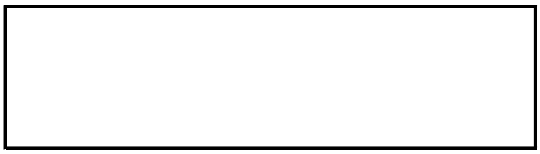

⑤
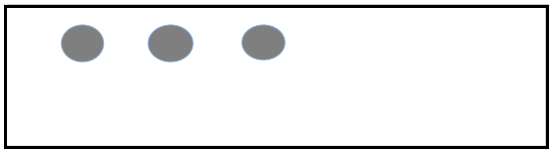
と
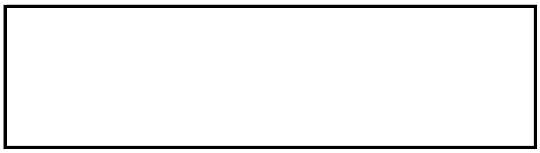